Contraception

Name..... Class.....

ACTIVITY 1

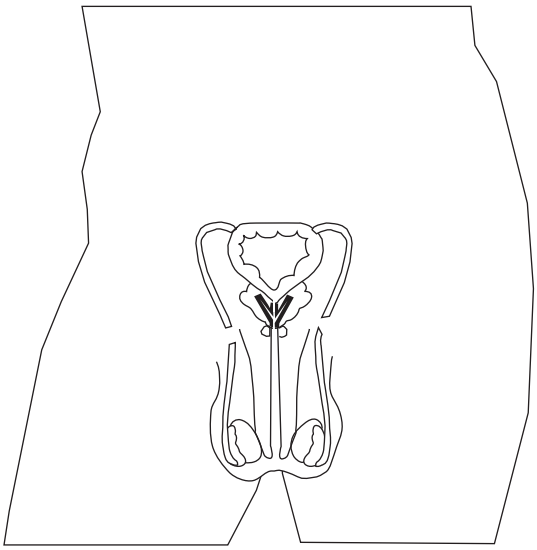

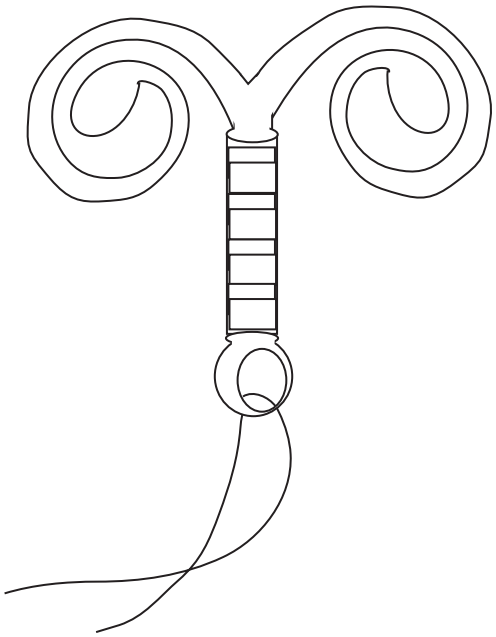

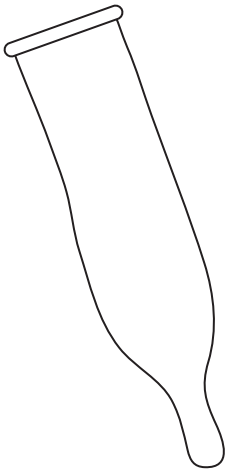

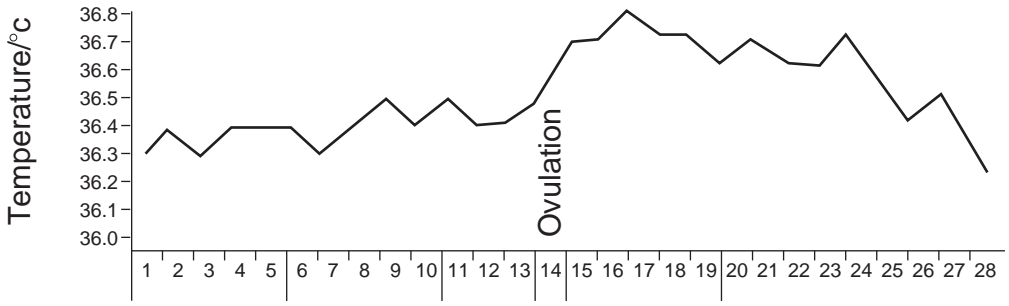

The diagrams below represent four methods of birth-control.

(a) Using the keywords below identify and label the diagrams.

Barrier	**Mechanical**	**Surgical**	**Natural**
Intra-uterine device	**Vasectomy**	**Rhythm method**	**Condom**

durex
Boots LEARNING STORE
www.bootslearningstore.com
UNIPATH

Contraception

ACTIVITY 2

(b) For each method of contraception above give 2 advantages and 2 disadvantages for their use.

Method _____

_____

_____

_____

Method _____

_____

_____

_____

Method _____

_____

_____

_____

Method _____

_____

_____

_____